For reasons of copyright, some material has been removed from this d

www.PapaCambridge.com

UNIVERSITY OF CAMBRIDGE INTERNATIONAL EXAMINATIONS
General Certificate of Education Advanced Subsidiary Level and Advanced Leve

GEOGRAPHY **9696/01**

Paper 1 Core Geography **October/November 2007**

INSERT

3 hours

READ THESE INSTRUCTIONS FIRST

This Insert contains all the Figures referred to in the questions.

This document consists of **5** printed pages and **3** blank pages.

© UCLES 2007

www.PapaCambridge.com

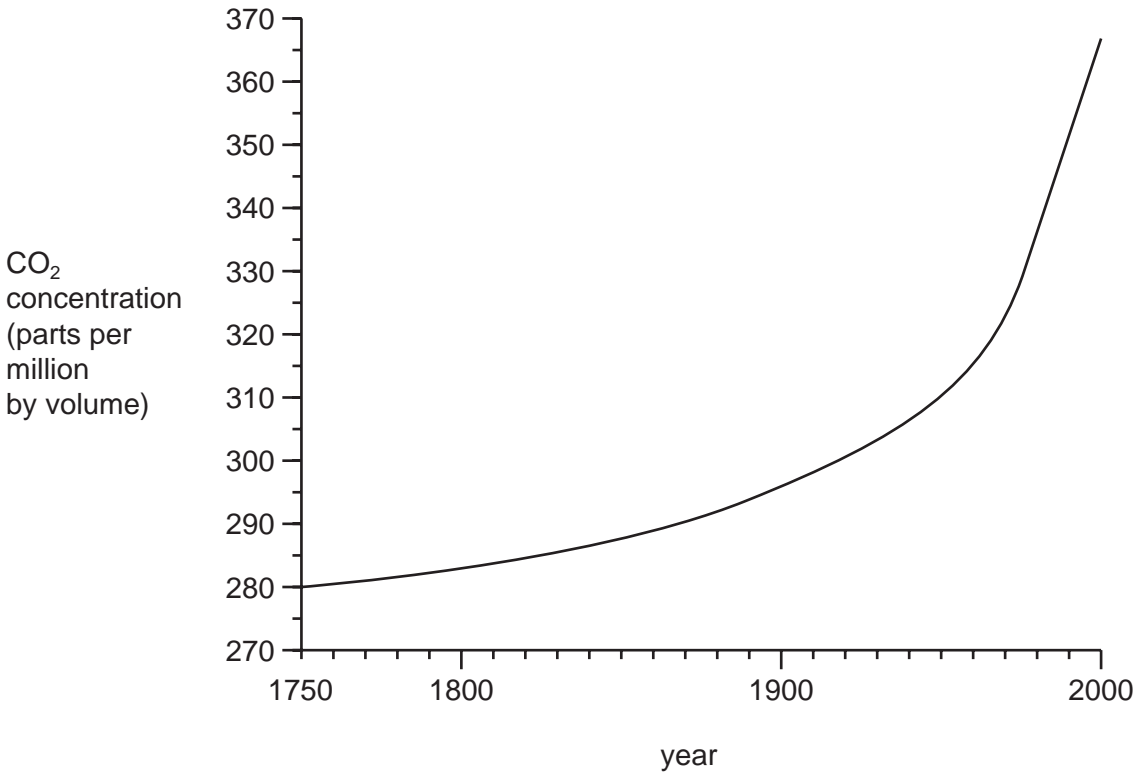

Fig. 1 for Question 2

Concentration of carbon dioxide in the atmosphere at Mauna Loa, Hawaii, 1750–200

www.PapaCambridge.com

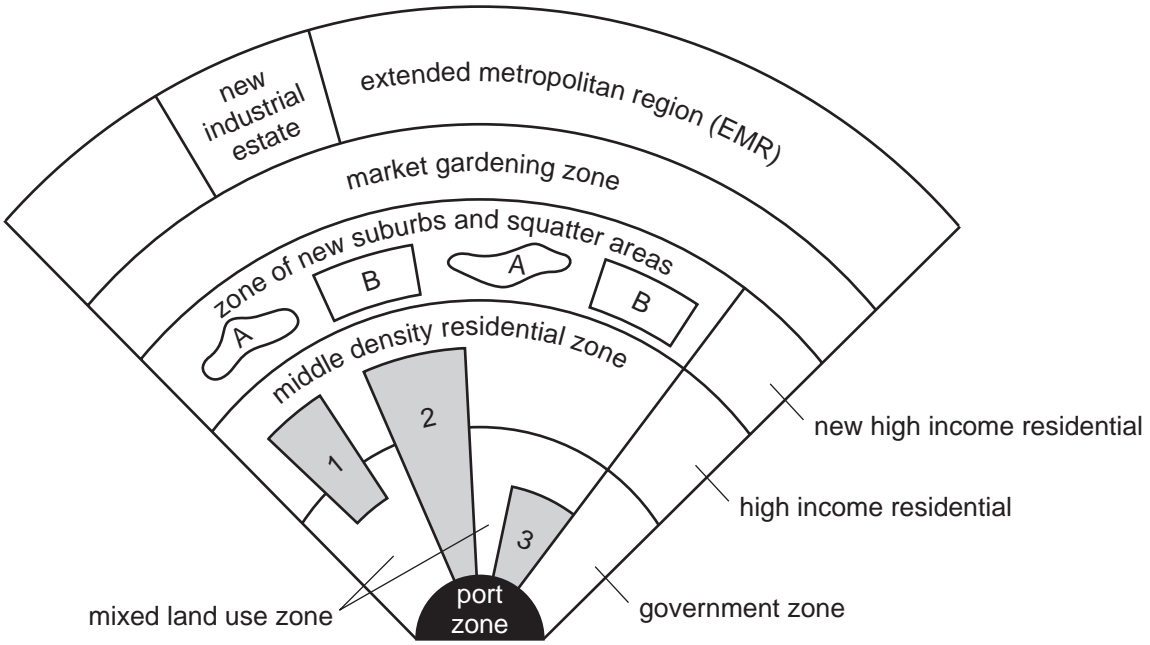

Fig. 3 for Question 4

A model of south-east Asian cities

KEY

▭	commercial zones
1	Indian
2	Chinese
3	Western
A	squatter settlements
B	new suburbs

www.PapaCambridge.com

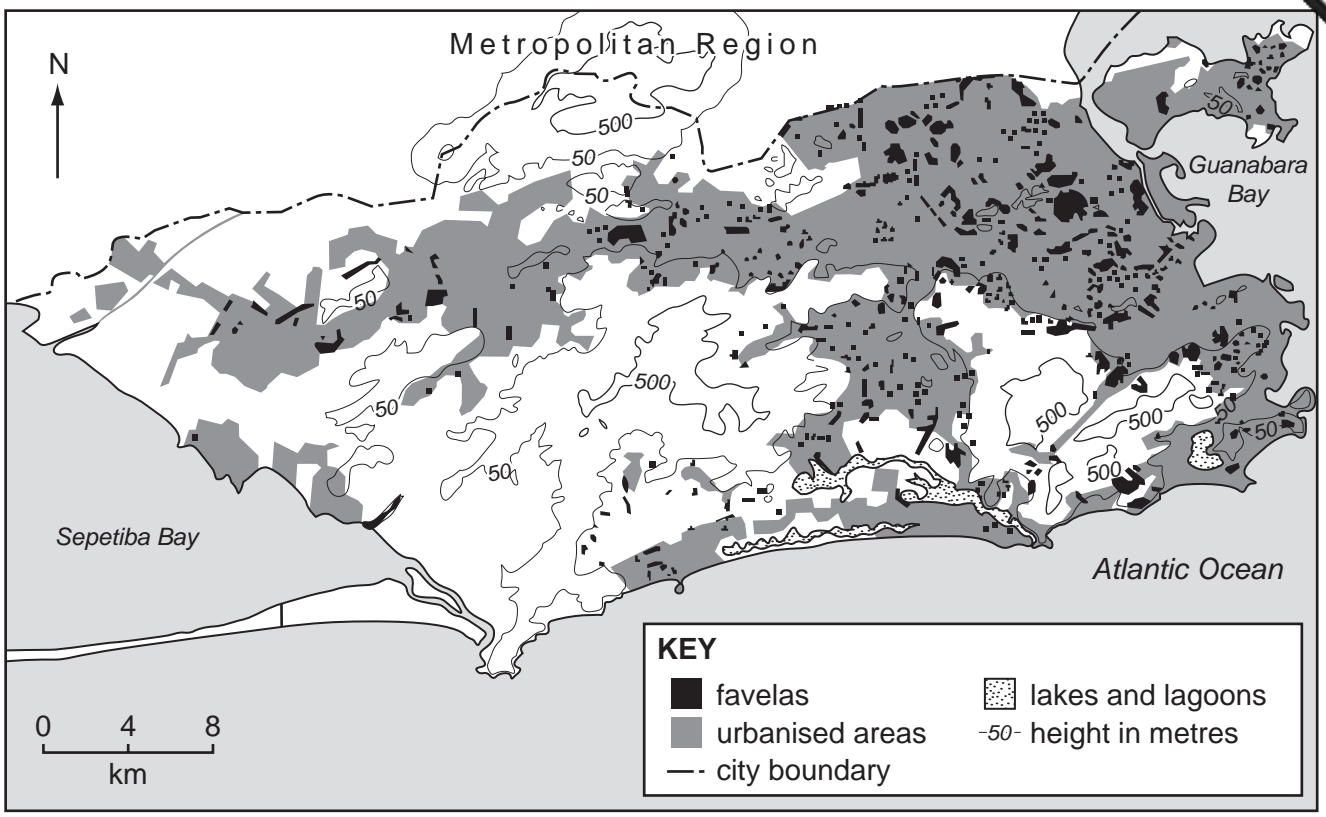

Fig. 4 for Question 10

Distribution of *favelas* (squatter settlements) in Rio de Janeiro, Brazil, 1997

BLANK PAGE

www.PapaCambridge.com

BLANK PAGE

www.PapaCambridge.com

BLANK PAGE

www.PapaCambridge.com

University of Cambridge International Examinations is part of the Cambridge Assessment Group. Cambridge Assessment is the brand name of University of